Name _____

Quick Check
15-2

About how long is the object?

1.

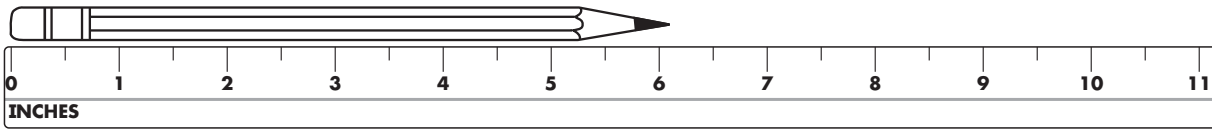

Ⓐ about 5 inches Ⓒ about 7 inches

Ⓑ about 6 inches Ⓓ about 8 inches

2.

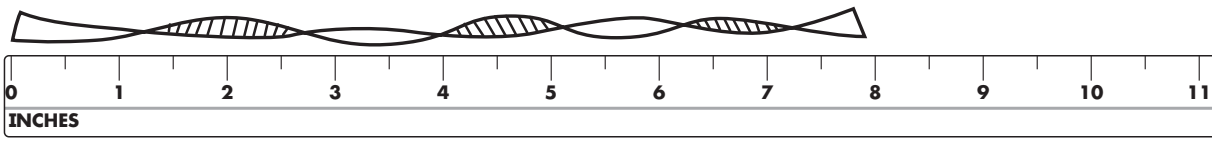

Ⓐ about 9 inches Ⓒ about 7 inches

Ⓑ about 8 inches Ⓓ about 6 inches

3.

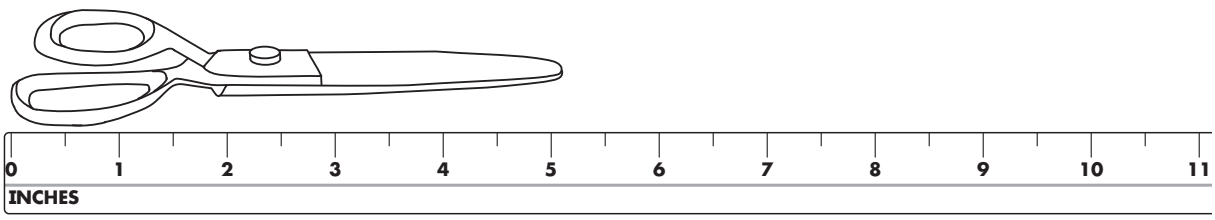

Ⓐ about 5 inches Ⓒ about 7 inches

Ⓑ about 6 inches Ⓓ about 8 inches

4. Writing in Math Tell how you use inches to measure length.

_____

_____

_____

Copyright © Pearson Education, Inc., or its affiliates. All Rights Reserved.