Name _____

Enrichment
15-7

Henry's Shapes

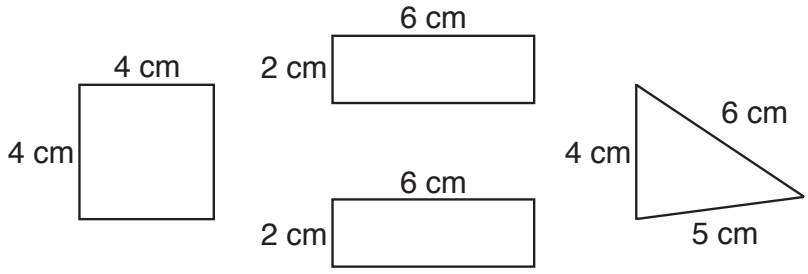

Henry uses these 4 blocks
to make two different shapes.

What is the distance around each shape?

1.

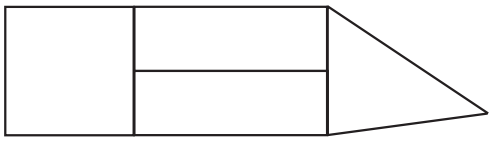

_____ cm

2.

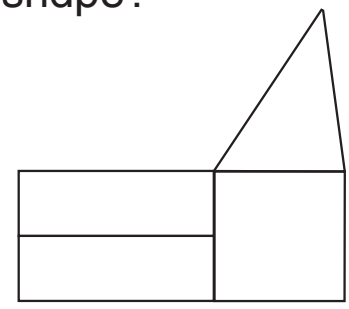

_____ cm

3. Draw a shape using 3 of Henry's blocks.
Find the distance around your shape.

The distance around my shape is _____ cm.

Copyright © Pearson Education, Inc., or its affiliates. All Rights Reserved.