Name _____

Quick Check
15-8

1.

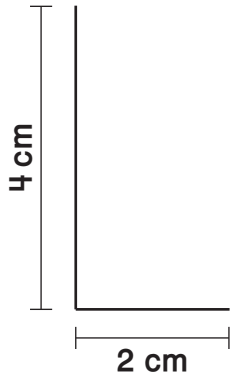

What is the total length of the path?

Ⓐ about 2 centimeters

Ⓑ about 4 centimeters

Ⓒ about 6 centimeters

Ⓓ about 8 centimeters

2. Peter measures a path that has a total length of 12 centimeters. Janna measures a path that has two parts. Each part measures 7 centimeters.

How much longer is Janna's path than Peter's path?

Ⓐ 14 centimeters

Ⓑ 10 centimeters

Ⓒ 7 centimeters

Ⓓ 2 centimeters

3.

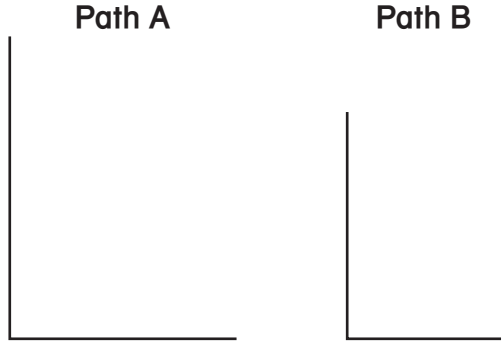

Use a centimeter ruler.

Measure each path at the right.

Path A _____ cm

Path B _____ cm

Which path is longer? Circle. Path A Path B

How much longer is the longer path? _____ centimeters

Copyright © Pearson Education, Inc., or its affiliates. All Rights Reserved.