Name _____

Practice
15-9

Problem Solving: Use Objects

Measure each path.

1. 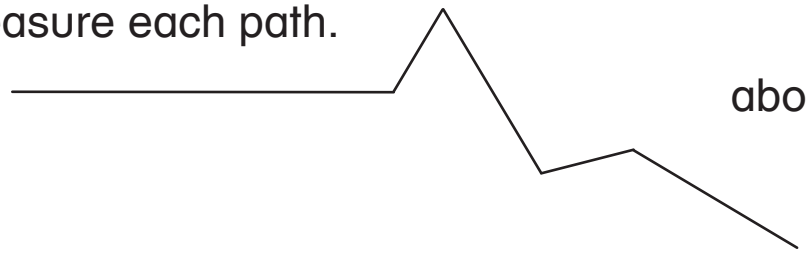

about _____ inches

2. 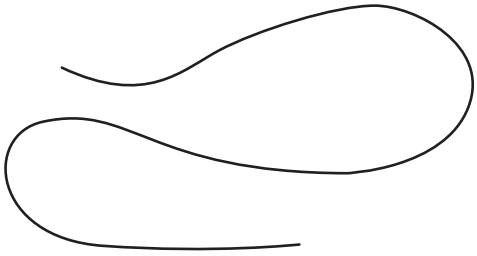

about _____ inches

3. 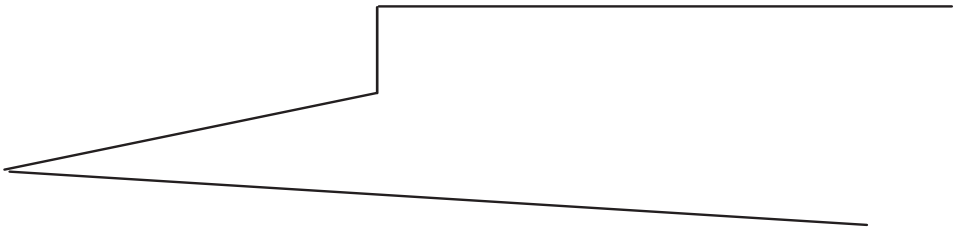

about _____ inches

4. 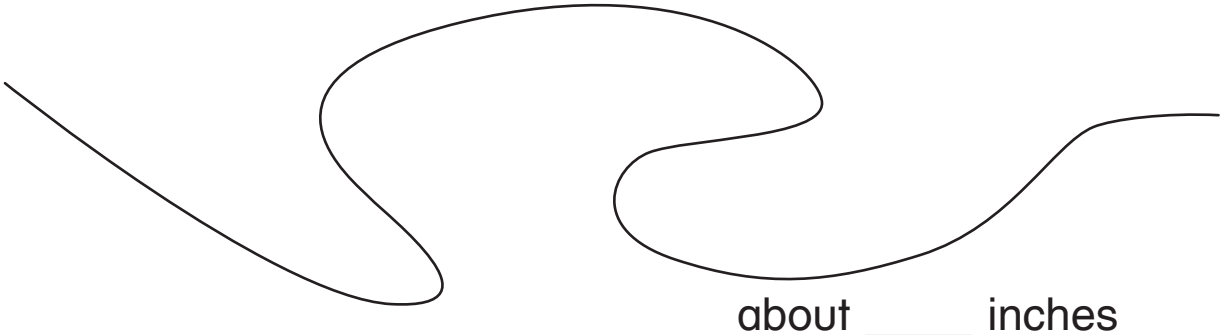

about _____ inches

5. Reasoning Mrs. Green sews these patterns on cloth with thread using her sewing machine. She needs to know how much thread to buy. Which pattern does she need to measure with string?

Ⓐ

Ⓑ 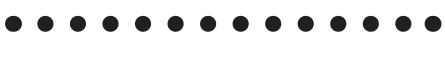

Ⓒ

Ⓓ 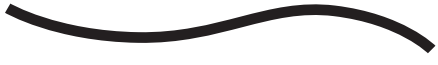

Copyright © Pearson Education, Inc., or its affiliates. All Rights Reserved.